Bug Division

Fill in the gray boxes with numbers or by circling groups.

The first number is the total number of bugs

The second number is how many groups

The answer is how many in each group

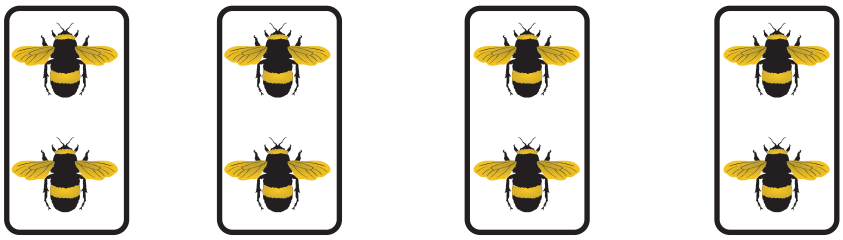	8 ÷ 4 =	2
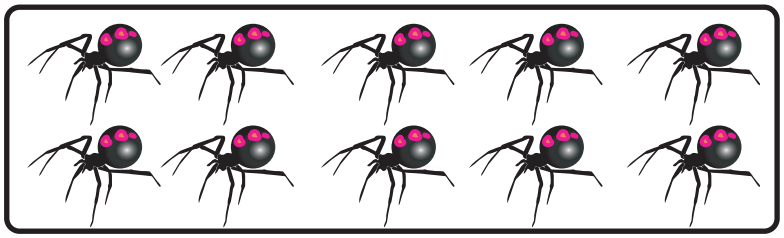	10 ÷ ☐ =	☐
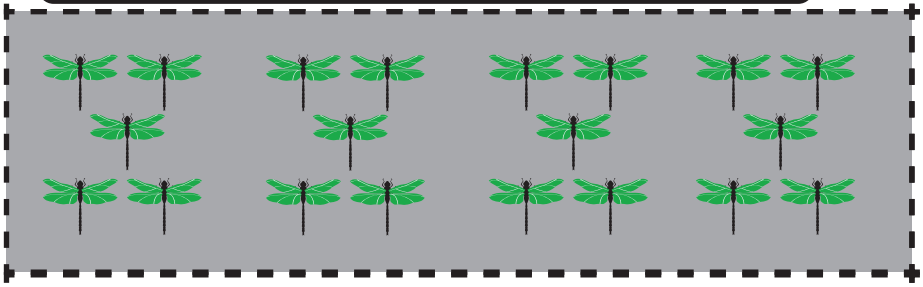	20 ÷ 5 =	☐
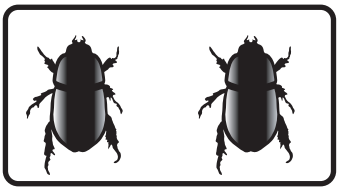	☐ ☐ ☐ =	2
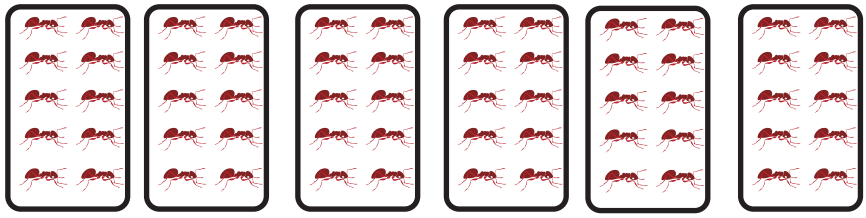	60 ÷ ☐ =	☐
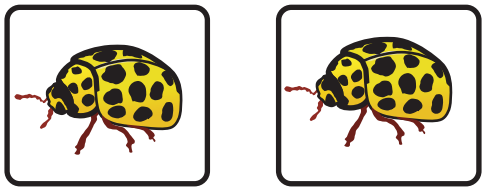	☐ ÷ ☐ =	☐